Name _____

Spring Insects Addition

Directions: Complete each equations.

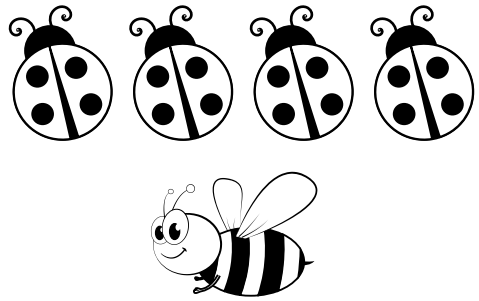

4 + 1 = ___

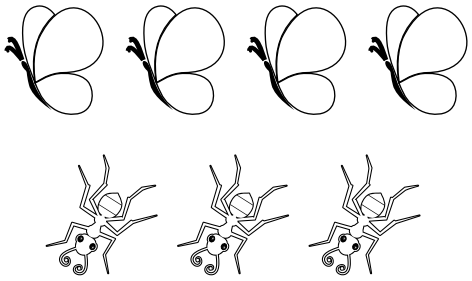

4 + 3 = ___

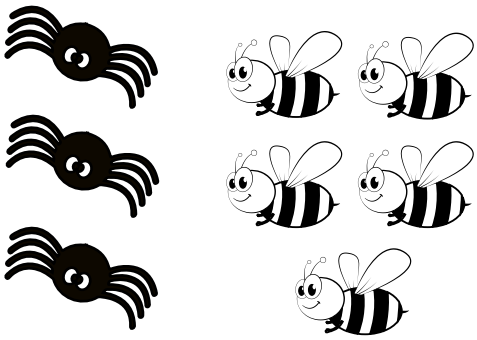

3 + 5 = ___

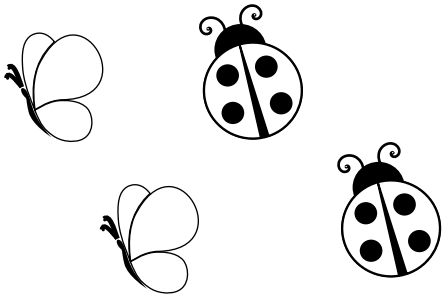

2 + 2 = ___

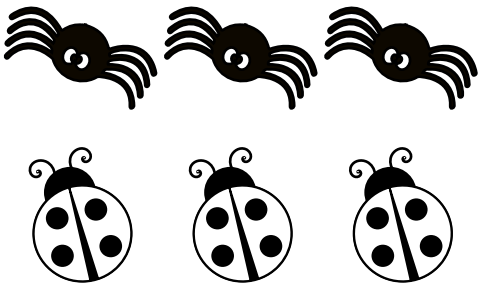

3 + 3 = ___

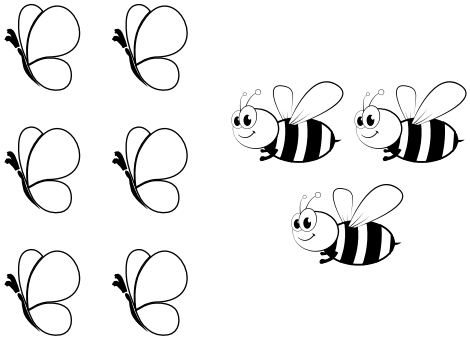

6 + 3 = ___

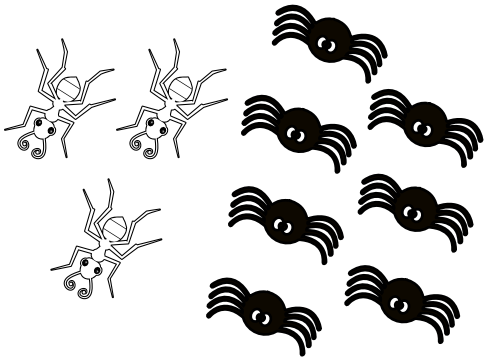

3 + 7 = ___

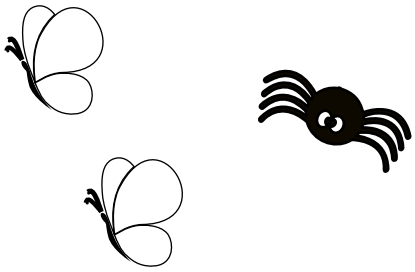

2 + 1 = ___

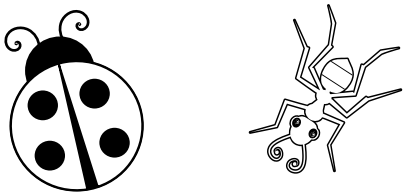

1 + 1 = ___

Name _____

Spring Flowers Addition

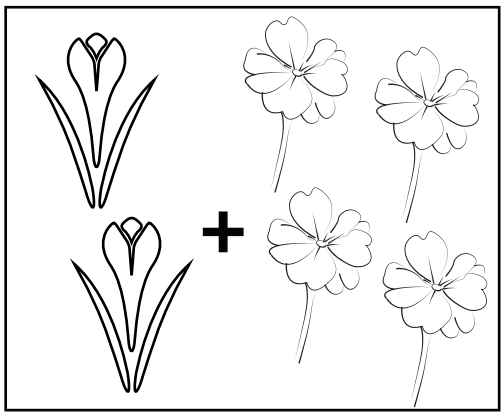

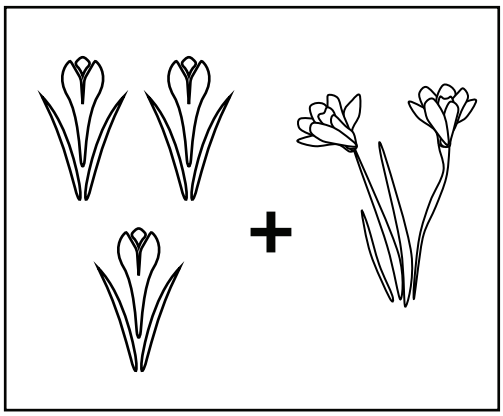

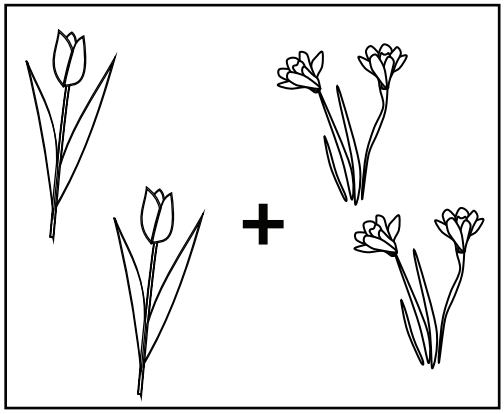

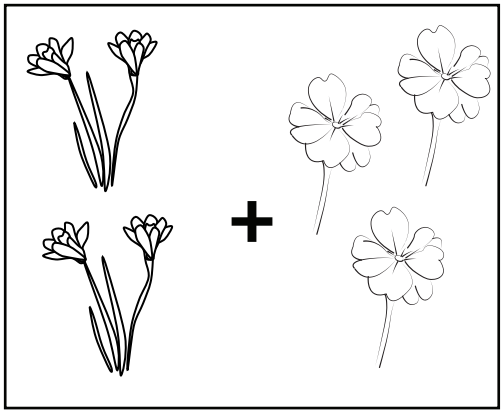

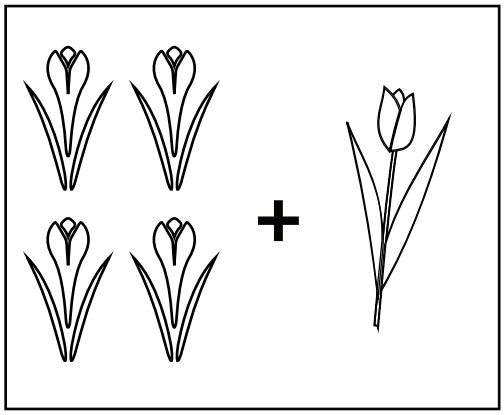

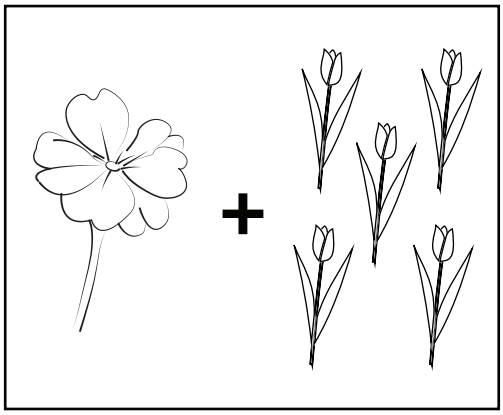

Directions: Connect the same sums with a line.

Name _____

Spring Addition

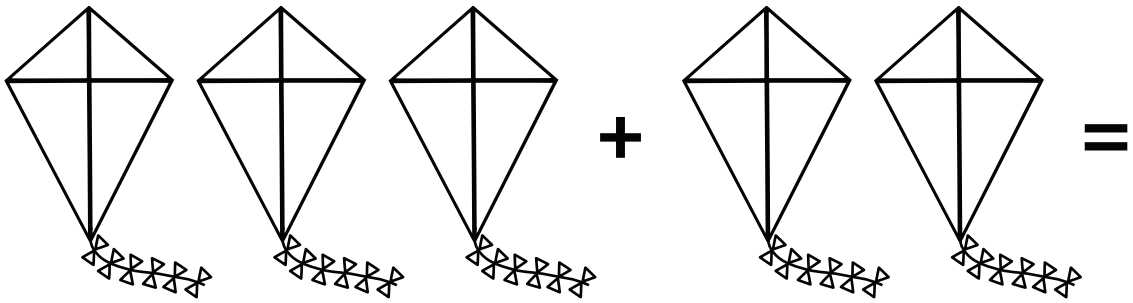

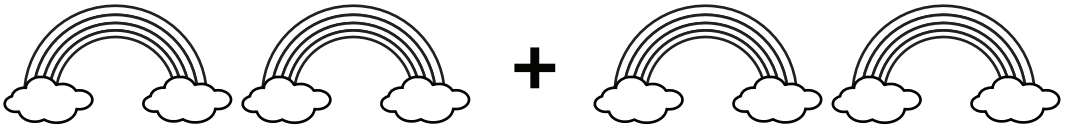

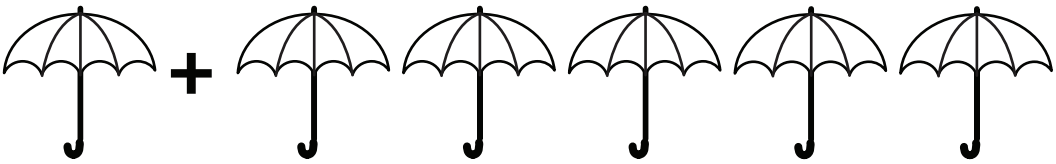

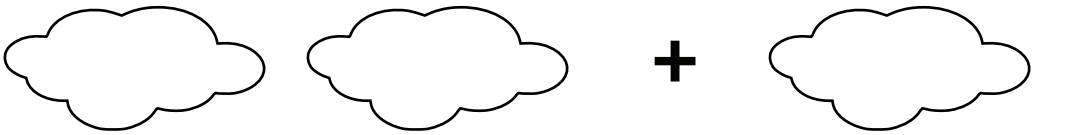

Directions: Cut and paste the correct number to solve the addition problems.

4	6	3	5