Name _____

Spring Measurement

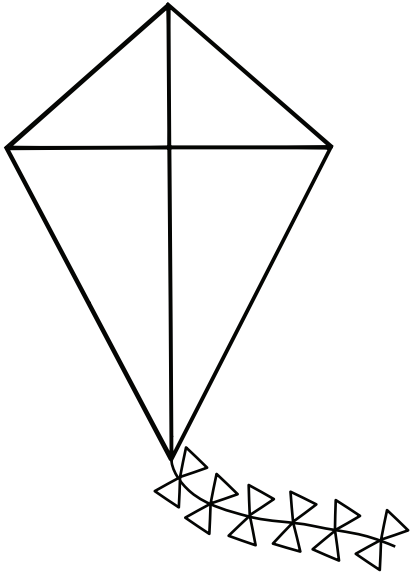

Directions: Color the blocks to measure the height of each object. Write the number.

6
5
4
3
2
1

6
5
4
3
2
1

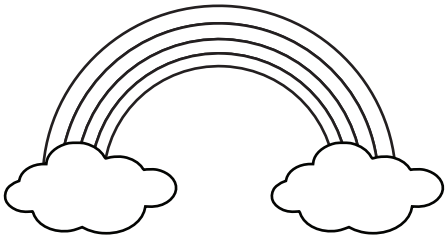

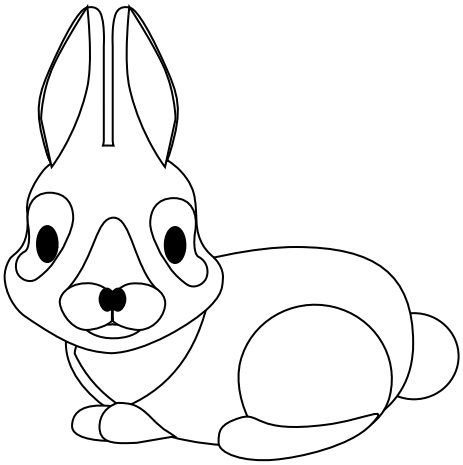

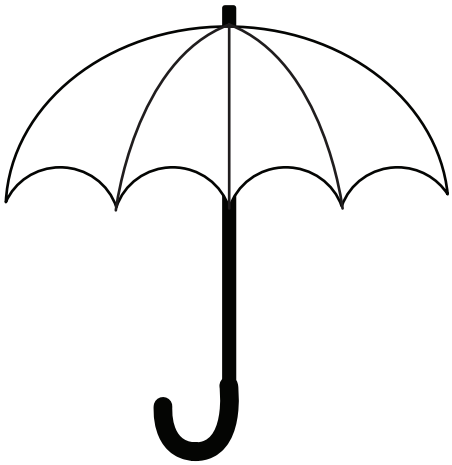

6
5
4
3
2
1

6
5
4
3
2
1

Name _____

Spring Measurement

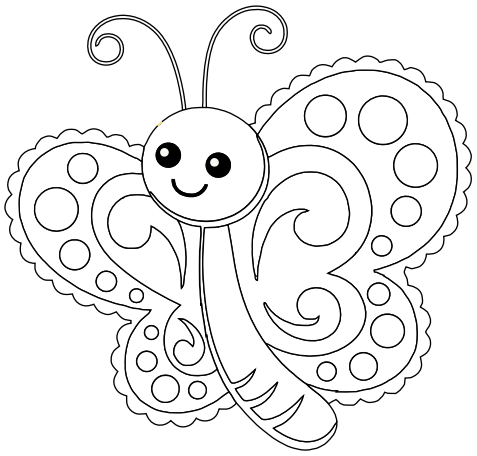

Directions: Color the blocks to measure the height of each object.
Write the number.

6
5
4
3
2
1

6
5
4
3
2
1

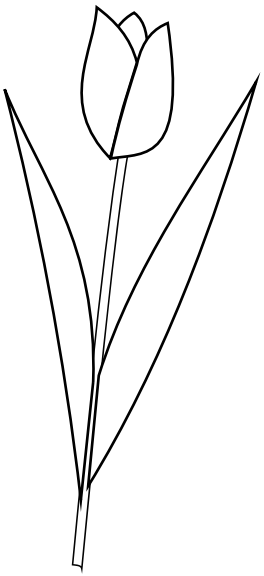

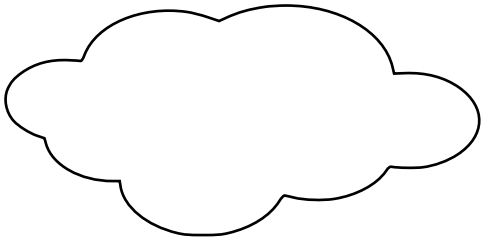

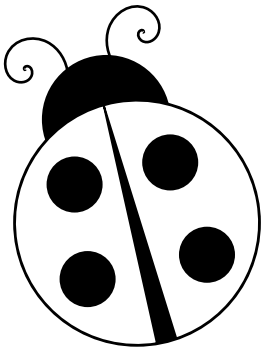

6
5
4
3
2
1

6
5
4
3
2
1

Name _____

Spring Measurement

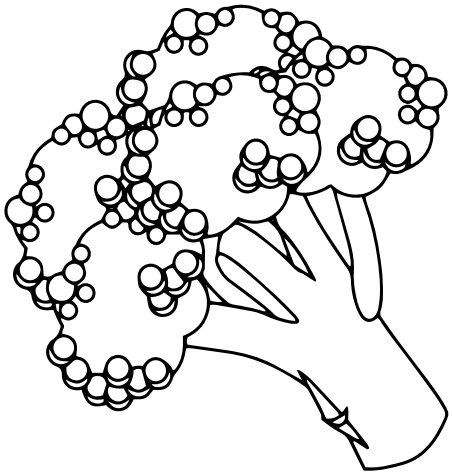

Directions: Color the blocks to measure the height of each object. Write the number.

6
5
4
3
2
1

6
5
4
3
2
1

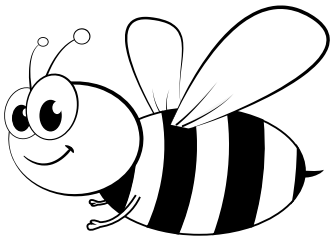

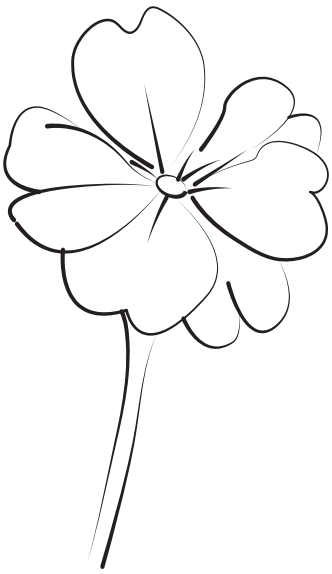

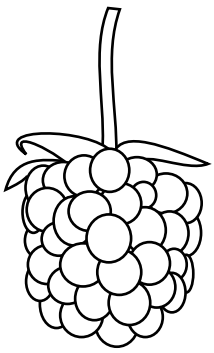

6
5
4
3
2
1

6
5
4
3
2
1