Name _____

Ice Cream Counting

Directions: Count the ice creams and circle the correct number.

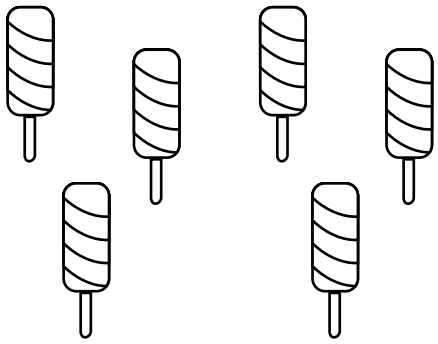

4 8 6

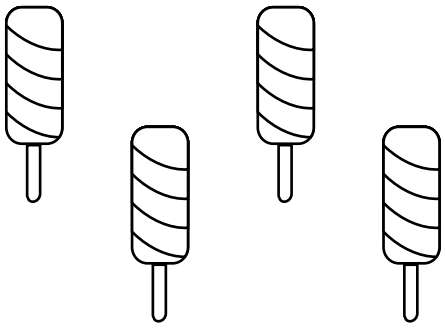

4 9 5

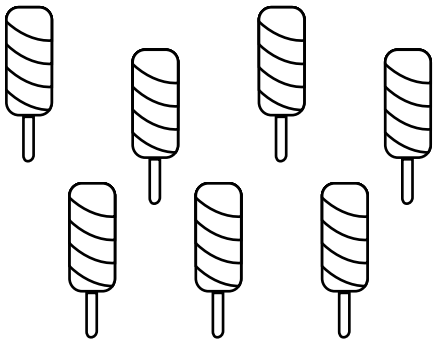

3 7 8

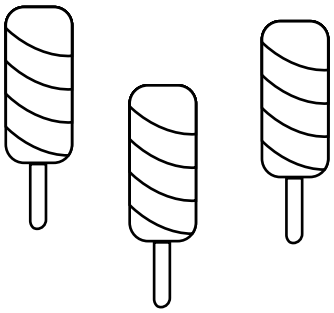

3 6 2

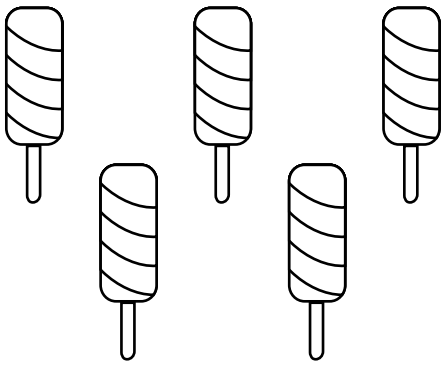

6 5 4

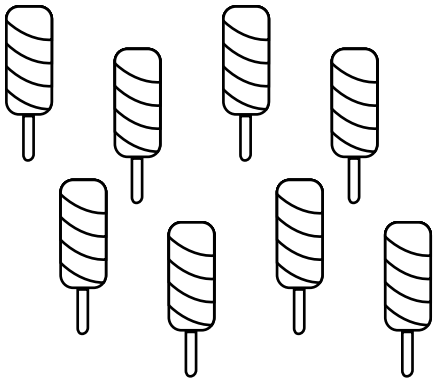

8 7 9

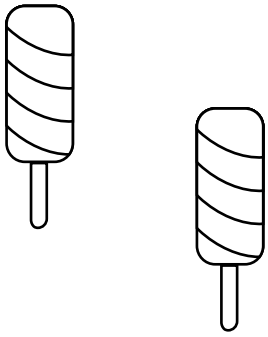

2 3 1

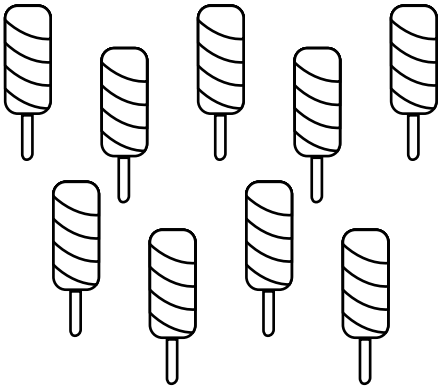

7 8 9

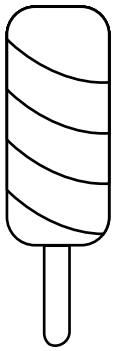

3 1 4

Name _____

Balloon Counting

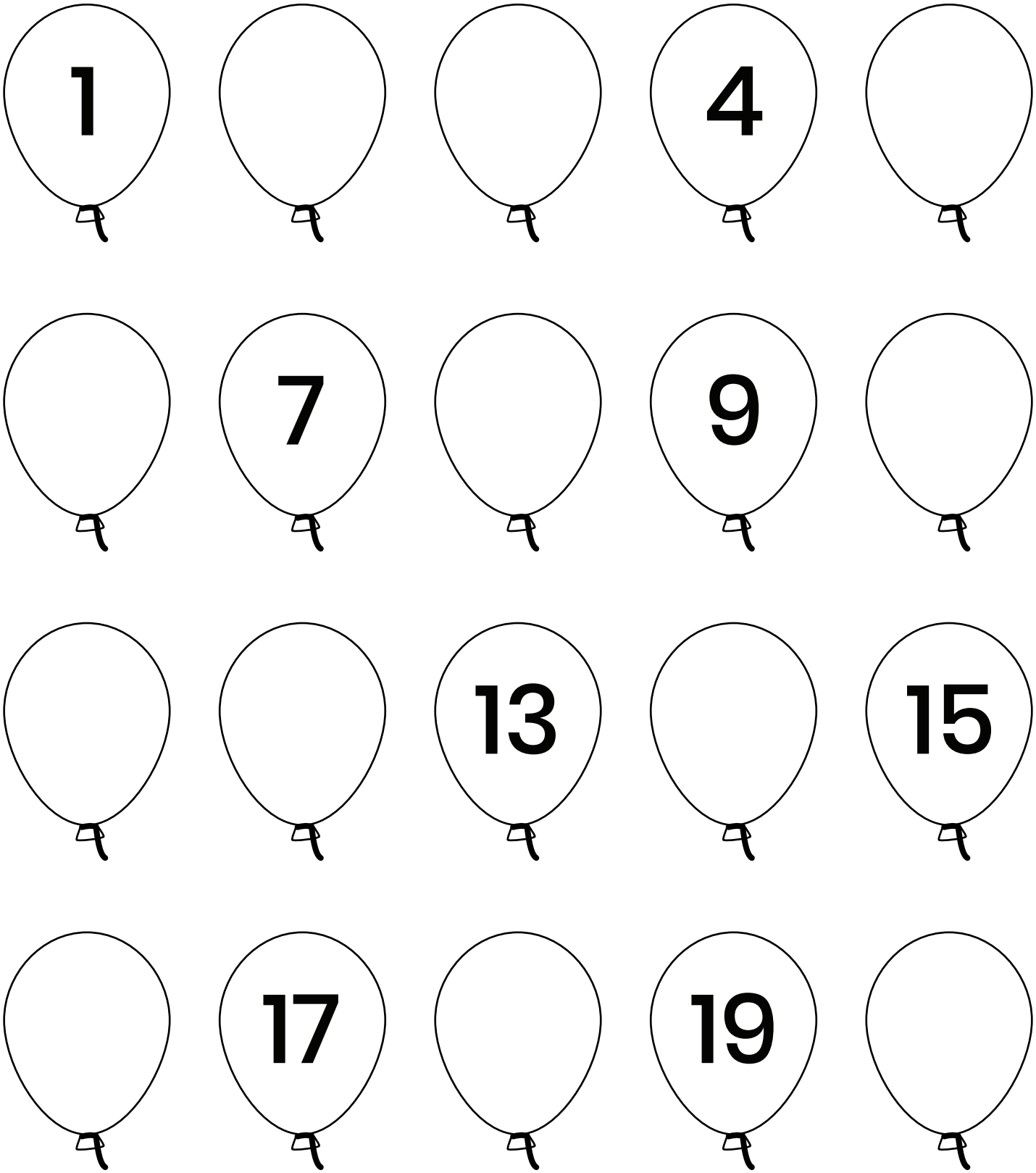

Directions: Count and write the missing numbers.

Name _____

Ice Cream Scoop Counting

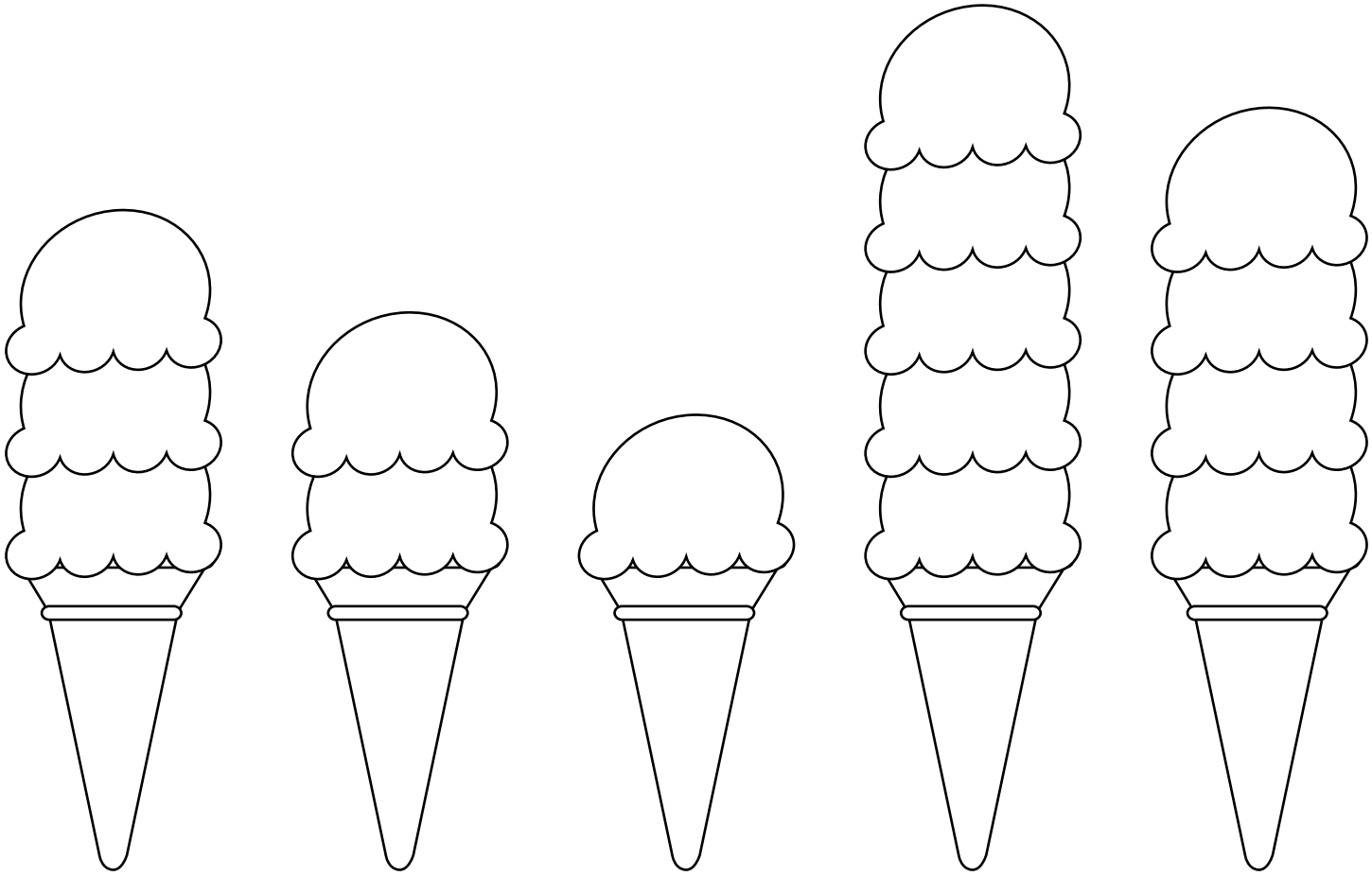

Directions: Count the scoops, cut and paste the correct number.

1	2	3	4	5